2 ADDITION AND SUBTRACTION

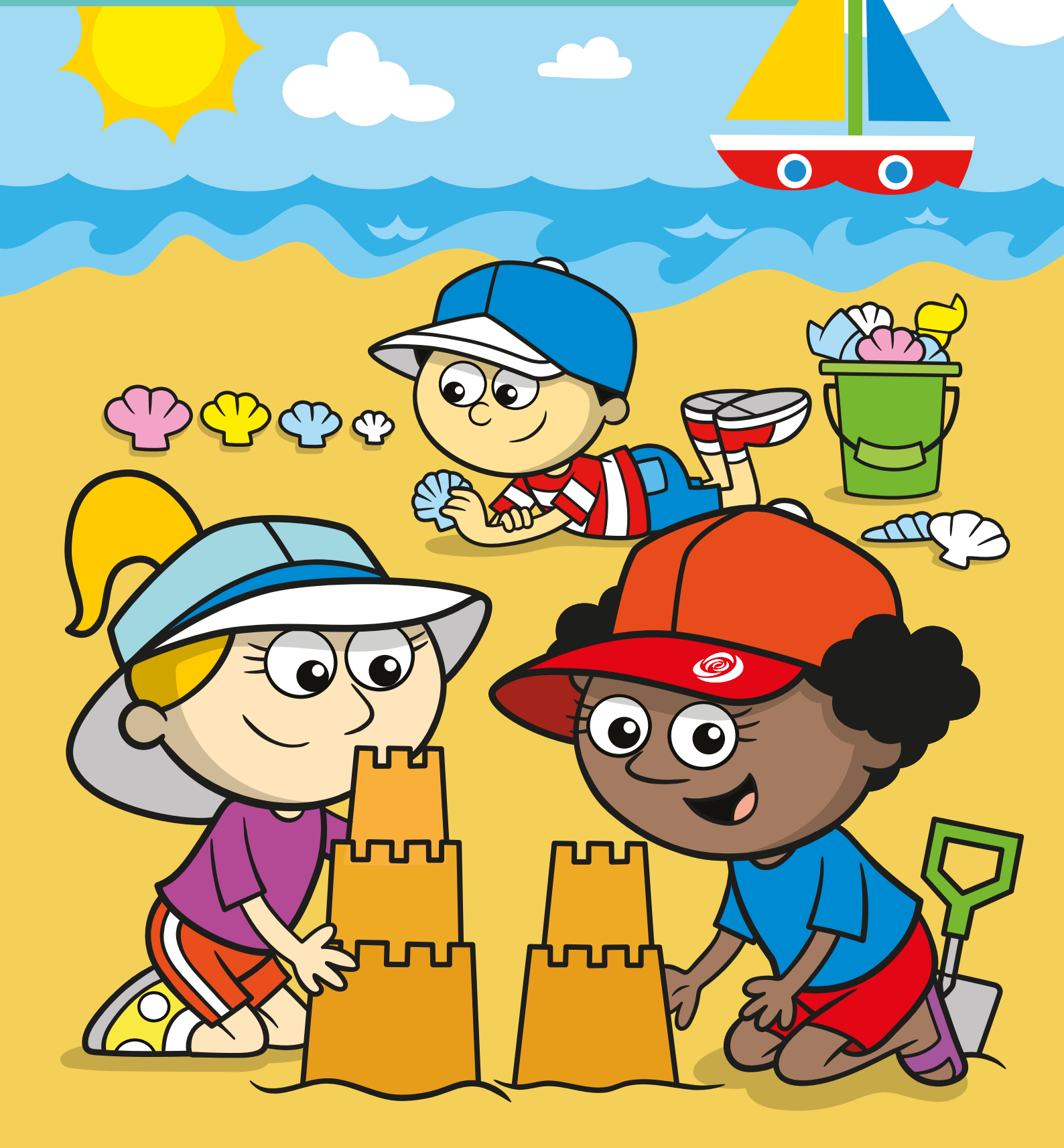

From White Rose Maths schemes for Year 2 Autumn Term

BLOCK 2 - ADDITION AND SUBTRACTION

1 Complete the part-whole models.

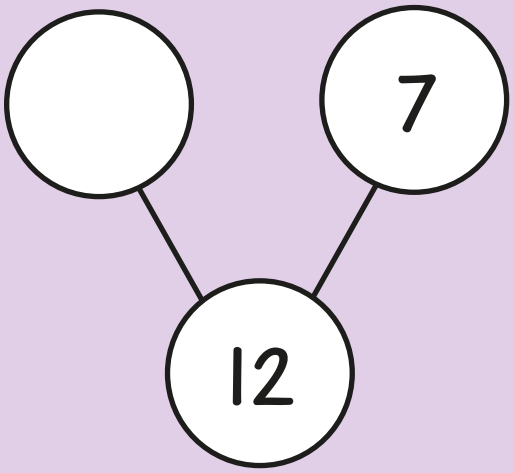

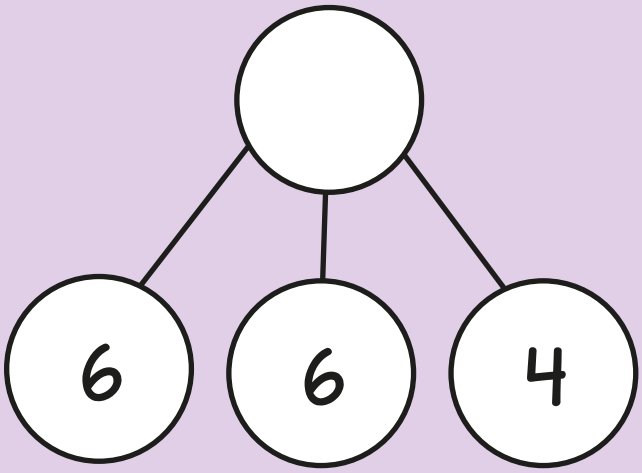

2 Use the bar model to complete the number sentences.

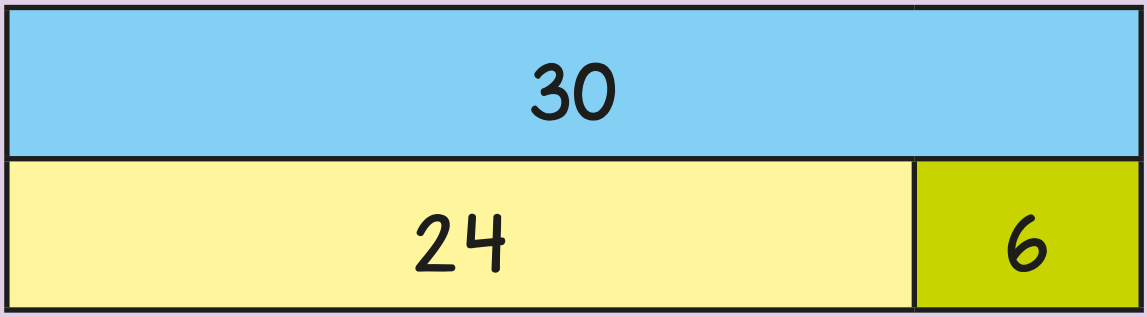

6 + ☐ = 30

☐ − ☐ = 24

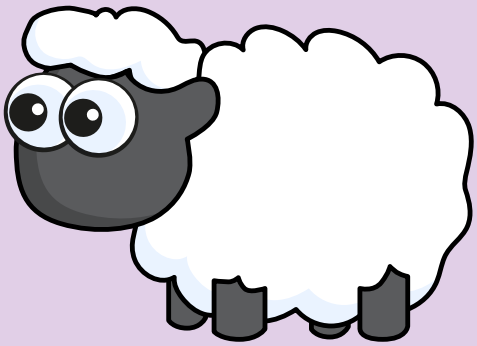

© White Rose Maths 2020

3 Complete the table.

10 less	Number	10 more
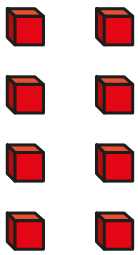	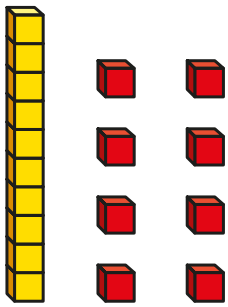	
	eighteen	

4 Mo makes this number.

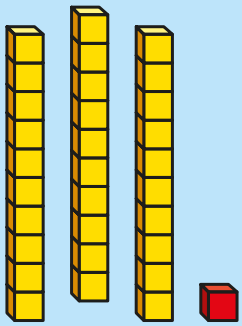

Annie makes this number.

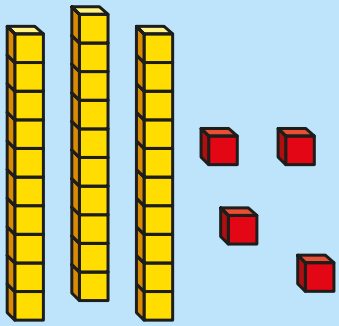

What is the total of their numbers?

© White Rose Maths 2020

5

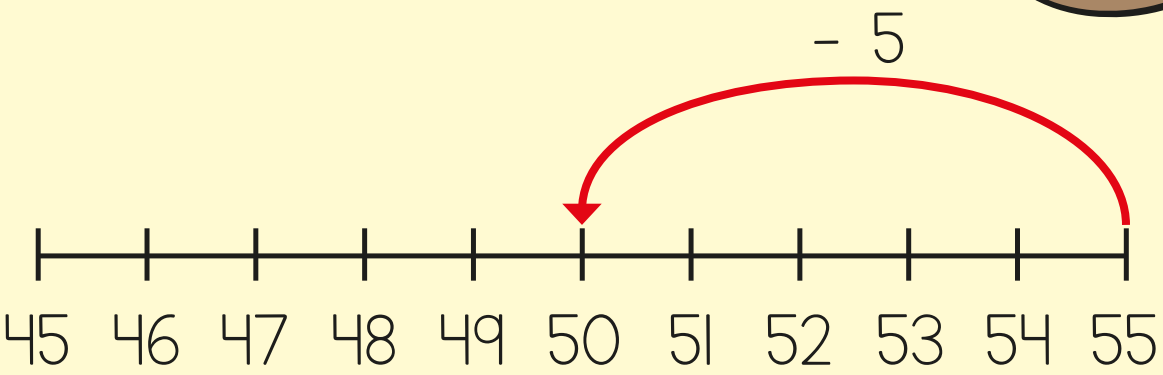

Amir is working out 55 - 9

He uses a number line.

How many more does Amir need to subtract?

What is the answer to 55 - 9?

6

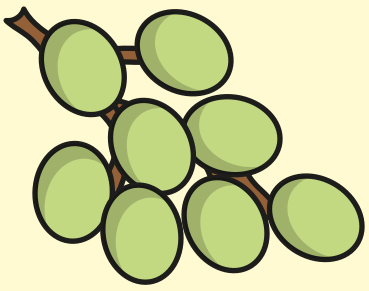

Sam has 30 grapes.

She eats 14 grapes.

How many grapes are left?

© White Rose Maths 2020

7 Circle **two** numbers that total 100

32 42 52 58 68 78

8

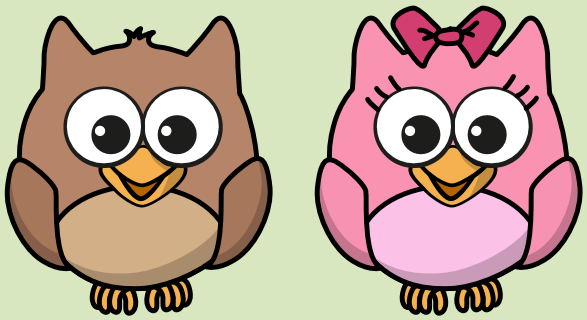

Here are three digit cards.

5	7	8

Use the cards to find two different ways to complete the number sentence.

☐ + ☐☐ = 65

☐ + ☐☐ = 65

© White Rose Maths 2020

Answers

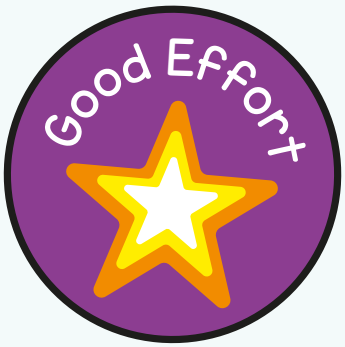

1

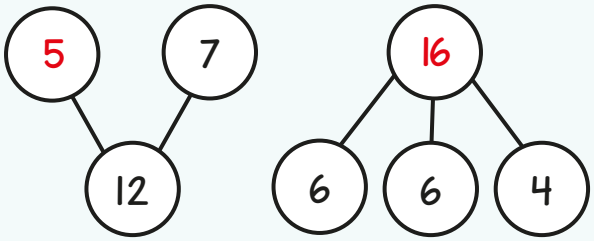

2 6 + 24 = 30

30 - 6 = 24

3

10 less	Number	10 more
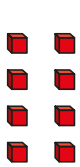	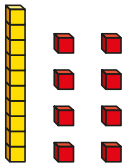	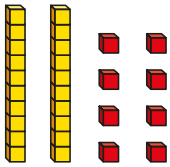
eight	eighteen	twenty-eight

4 65

5

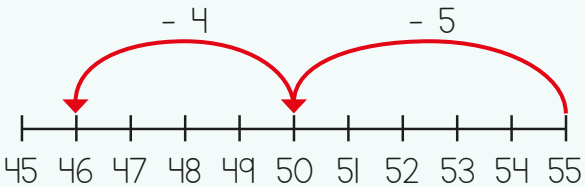

Amir needs to subtract 4 more.

The answer is 46

6 16 grapes

7 32 42 52 58 68 78

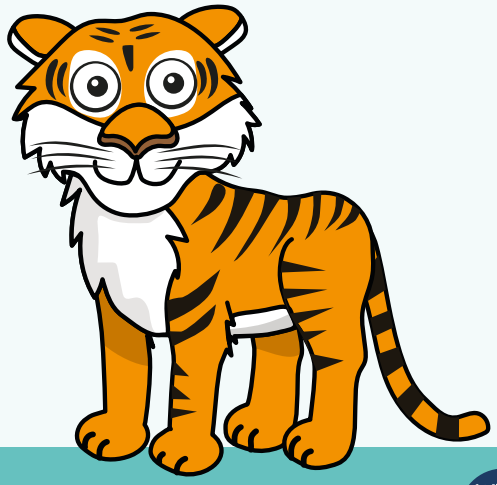

8 8 + 57 = 65

7 + 58 = 65

© White Rose Maths 2020